Name _____ Date _____

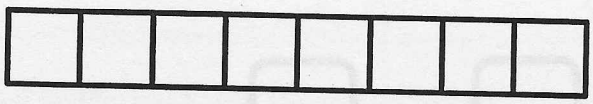

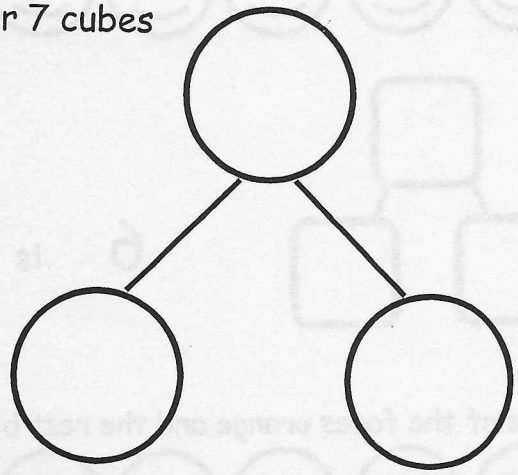

These squares below represent cubes. Color 7 cubes green and 1 blue. Fill in the number bond.

☐ is ☐ and ☐

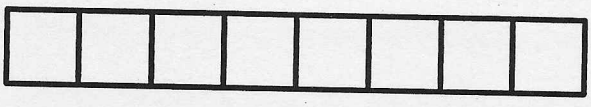

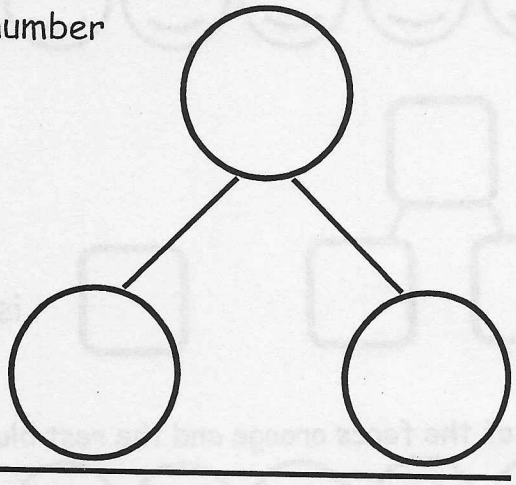

Color 6 cubes green and 2 blue. Fill in the number bond.

☐ is ☐ and ☐

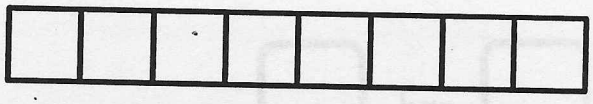

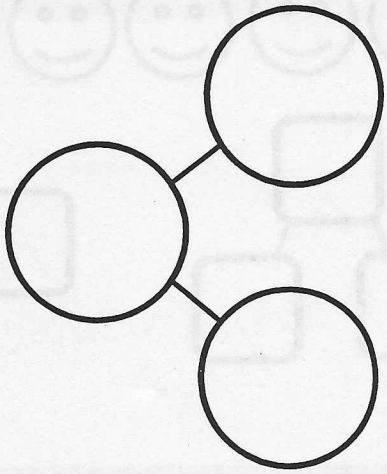

Color some cubes green and the rest blue. Fill in the number bond.

☐ is ☐ and ☐

© 2015 Great Minds. eureka-math.org
GK-M4-TE-1.3.0-06.2015

(cc) BY-NC-SA This work is licensed under a Creative Commons Attribution-NonCommercial-ShareAlike 3.0 Unported License.